WJEC CBAC

Name:

Comparing shapes

AC 3.1

Name each shape and write two comparisons for each pair. Use some of the words below to help you.

Straight **Flat** **Curved** **Round**

Taller **Longer** **Shorter** **Solid**

Shape A	Shape B	Comparison
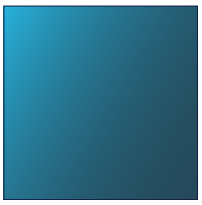	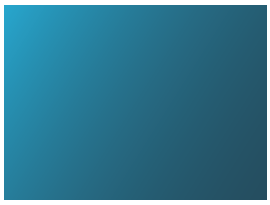	
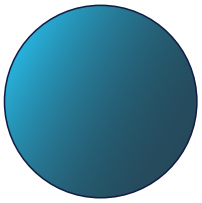	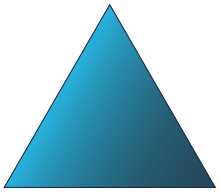	
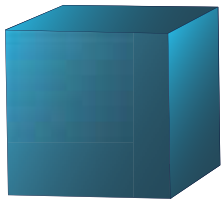	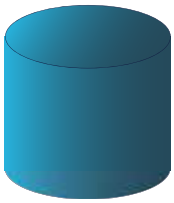	
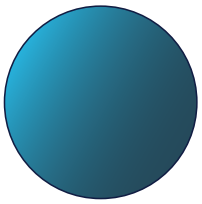	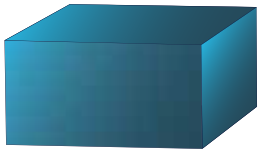	